WHAT'S ALL THE FUSS ABOUT CORNWALL?

This week's focus question: Why is Mining important to Cornwall?
This week's Maths focus : 2D shape

	ENGLISH	MATHS	ENQUIRY	ACTIVE
S E S S I O N 1	**COMPREHENSION** This week, we are looking into Cornwall's mining history! YOU WILL NEED HELP WITH THIS ACTIVTY. 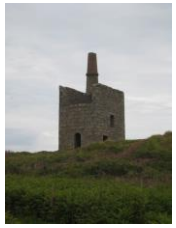 This is Ding, Dong Mine, the oldest tin mining site in Cornwall. It is in Penwith, near to Penzance and looks over St Michael's Mount (where the giant Cormoran supposedly built). Did you know that is wasn't just men that had to go mining? You would have had to as well! ***What do you think life was like in a mine?*** Watch this clip to see what life was like for a child miner. Although it is coal mining, not tin (what Cornwall is most famous for), conditions were the same. https://www.bbc.co.uk/bitesize/clips/z73b4wx 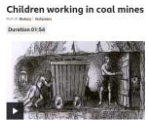 ACTIVITY: What would you be doing on a typical day in the mine? Talk about/make a list/draw your duties and some of the dangers you would face.	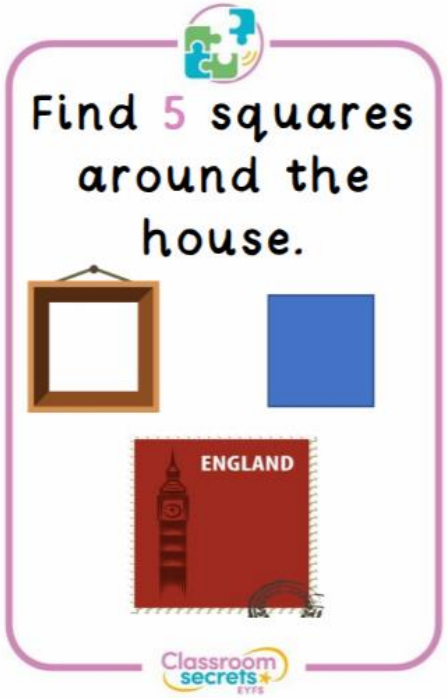 Make a list of what objects they are. How do you know that they are squares? Can you find 5 circles? Draw the objects with a circular face.	**HISTORY/SCIENCE:** Many children were used to working down a tin mine. *Do you think it would be safe for you to go down a mine?* ACTIVITY: LET'S DO A QUICK SCIENCE EXPERIMENT! Have a go at 'mining' using a yummy chocolate chip cookie! Then, use the results and the questions on the sheet to think about the question in red. CHOCOLATE CHIP MINING EXPERIMENT AIM: To investigate how safe it was to be a Cornish Miner **You will need:** 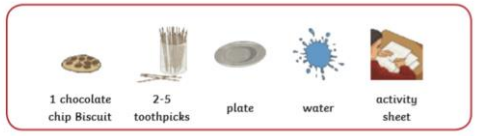 	**60 SECOND WEEKLY CHALLENGE** 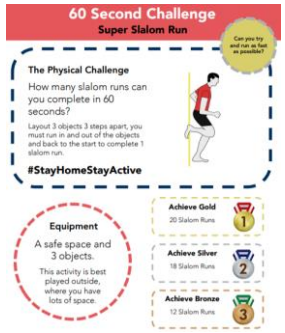 (BIGGER VERSION BELOW GRID)

WHAT'S ALL THE FUSS ABOUT CORNWALL?

This week's focus question: Why is Mining important to Cornwall?
This week's Maths focus : 2D shape

S E S S I O N 2	READING COMPREHENSION 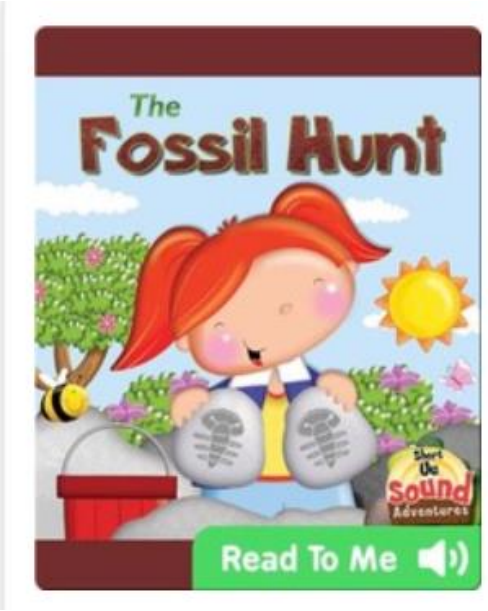 https://www.getepic.com/app/read/13856 Read 'Fossil Hunt' using the Read To Me feature. ACTIVITY: RETELL THE STORY TO SOMEONE IN YOUR HOUSE. CAN YOU EXPLAIN WHAT A FOSSIL IS? HAVE YOU FOUND ONE YOURSELF?	2D Shape Hunt Count and colour the 2D shapes hidden in this summer scene. 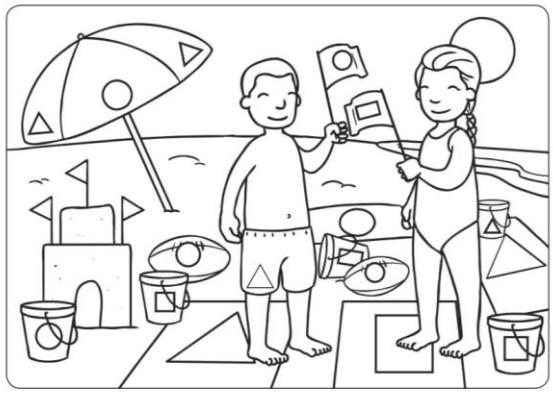 If you can print then complete the colouring sheet. (Bigger version below) If not, then draw your own pictures with hidden 2D shapes for someone in your house to find!	ART LOOK AT THE PICTURES BELOW THE GRID. THEN: **Label and colour in a miner using the sheet at the bottom of the grid** **Or** **Follow this link and have a go a drawing a miner! You could draw yourself as one!** https://www.youtube.com/watch?v=P3LXbDzSrB4 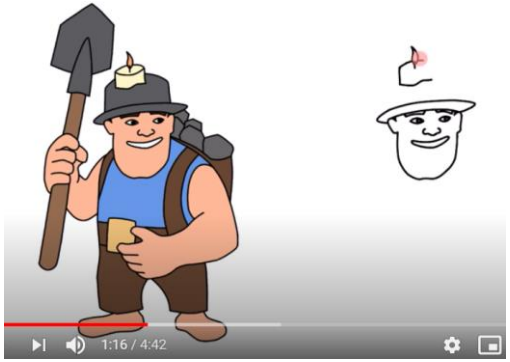 	Choose 1 activity: • Super Movers • iMovers PLUS: Let's Dance! https://www.youtube.com/playlist?list=PLJnn5H8Y_tYE3LdXoJIG_azMC2l5TjCON

WHAT'S ALL THE FUSS ABOUT CORNWALL?

This week's focus question: Why is Mining important to Cornwall?
This week's Maths focus : 2D shape

S E S S I O N 3

SPaG

CAPITAL LETTERS AND FULL STOPS

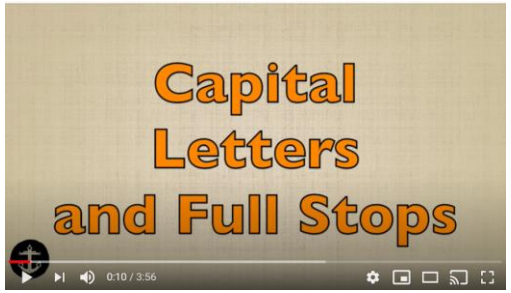

WATCH:

https://www.youtube.com/watch?v=hjvfcS3K7zM

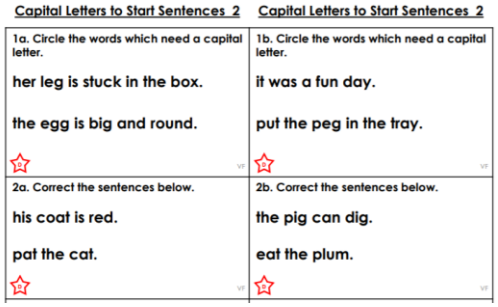

ACTIVITY:

(SEE WORKSHEET ATTACHED.)

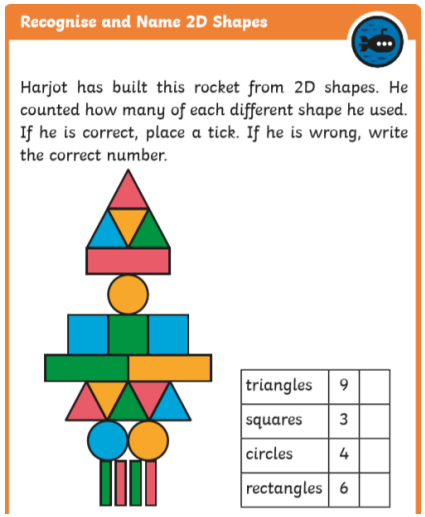

Capital Letters to Start Sentences 2	Capital Letters to Start Sentences 2
1a. Circle the words which need a capital letter. her leg is stuck in the box. the egg is big and round.	1b. Circle the words which need a capital letter. it was a fun day. put the peg in the tray.
2a. Correct the sentences below. his coat is red. pat the cat.	2b. Correct the sentences below. the pig can dig. eat the plum.

Recognise and Name 2D Shapes

Harjot has built this rocket from 2D shapes. He counted how many of each different shape he used. If he is correct, place a tick. If he is wrong, write the correct number.

triangles	9	
squares	3	
circles	4	
rectangles	6	

Complete the 2D shape activities (below grid).

If you cannot print them out, then just write down/discuss your answers.

SCIENCE: -

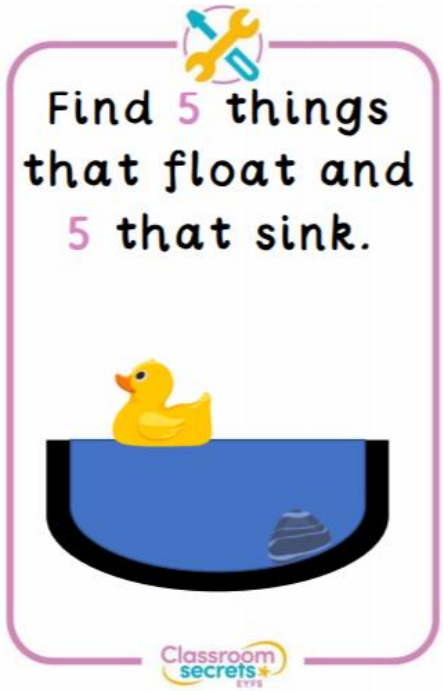

GO OVER THE LANGUAGE OF

FLOAT / SINK

Why do you think one objects floats and another does not? Tell an adult what you think and ask them to write it down and send it to me!

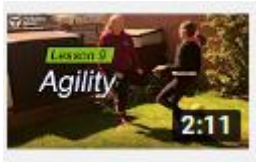

Try some activities from

#ThisIsPE

https://www.youtube.com/playlist?list=PLYGRaluWWTojV3An2WEgsQ4qGFy_91jDL

You can choose from lots of different skills. How fast are you at Fast Feet?

WHAT'S ALL THE FUSS ABOUT CORNWALL?

This week's focus question: Why is Mining important to Cornwall?
This week's Maths focus : 2D shape

S E S S I O N 4	TRICKY WORD PRACTISE 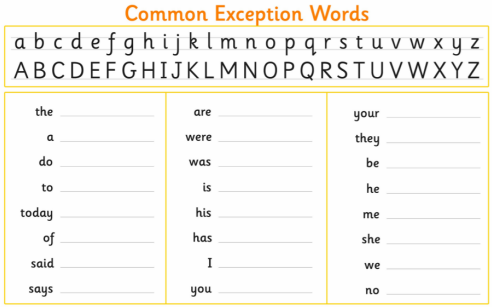 Common Exception Words a b c d e f g h i j k l m n o p q r s t u v w x y z A B C D E F G H I J K L M N O P Q R S T U V W X Y Z the ____ are ____ your ____ a ____ were ____ they ____ do ____ was ____ be ____ to ____ is ____ he ____ today ____ his ____ me ____ of ____ has ____ she ____ said ____ I ____ we ____ says ____ you ____ no ____ Print of the sheet or copy the words down. Look at which letters sit on the line, have tails below the line or are ladder letters reaching higher than the others.	Play Topmarks Shape Monster Game https://www.topmarks.co.uk/early-years/shape-monsters 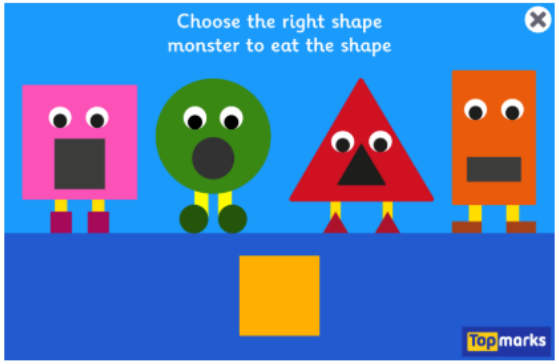 There are other shape games on the website if you want to choose another after!	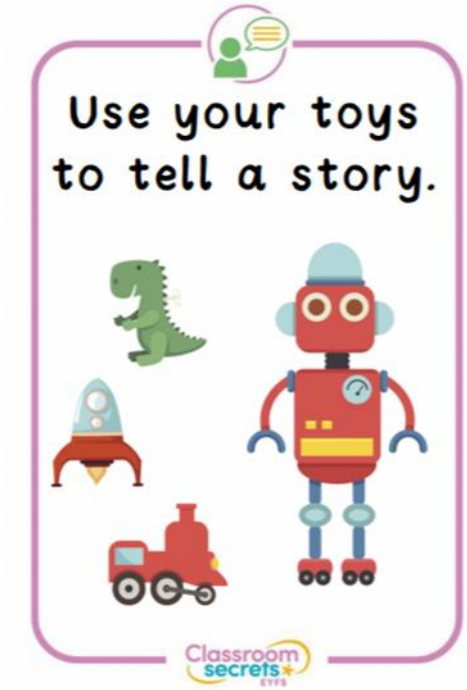 Give the characters names and try using different voices to match how they would talk. Perform your 'story' to the rest of your family in the house with you.	Choose 1 activity: • Joe Wicks (The Body Coach TV) Workout • iMovers PLUS: Go Noodle - GoNoodle for Families https://family.gonoodle.com/channels/zumba-kids

WHAT'S ALL THE FUSS ABOUT CORNWALL?

This week's focus question: Why is Mining important to Cornwall?
This week's Maths focus : 2D shape

S E S S I O N 5	WRITING TASK READ YOUR FAVOURITE BOOK WITH AN ADULT. DISCUSS WHICH CHARACTER YOU LIKE THE BEST AND WHY. ACTIVITY: 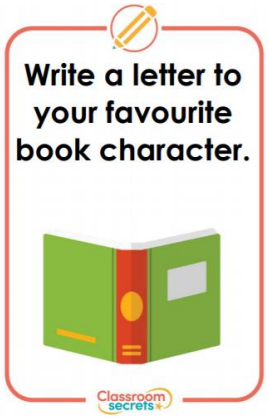 SUCCESS CRITERIA: • Think of 3 things you would like to ask them • Start with Dear… • Write in FULL sentences • Capital letter at the beginning of your sentence • Full stop at the end	https://www.bbc.co.uk/bitesize/topics/zjv39j6/articles/ztpwdmn 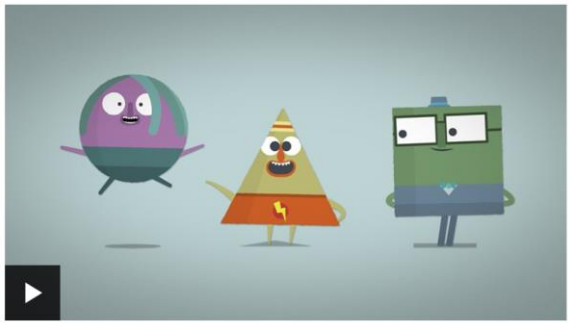 2D shapes have sides and corners, and are completely flat. Watch the video to learn all about 2D shapes, like **circles**, **triangles**, **squares**, **rectangles**, **pentagons**, **hexagons** and **octagons**! Watch the clip and complete the online activity and quiz! Well done – you are a 2D shape genius!	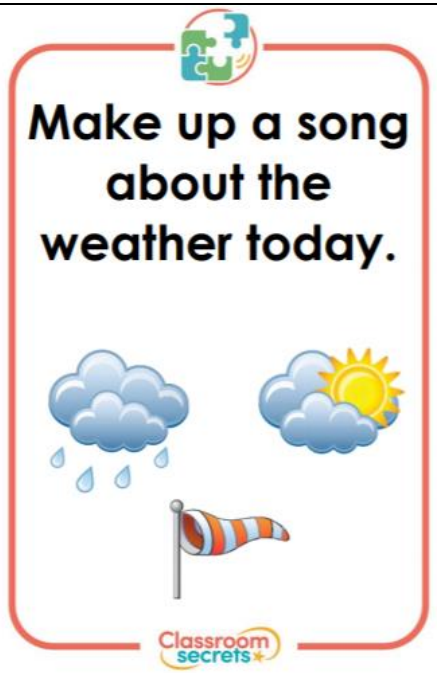 Look outside the window and discuss what the weather is like. List some words to describe the weather. Can they make their song rhyme?	Choose 1 activity: • Joe Wicks (The Body Coach TV) Workout • iMovers PLUS: https://www.youthsporttrust.org/pe-home-learning 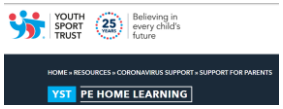 CHOOSE AN ACTIVITY AND DOWNLOAD A CHALLENGE CARD!

This week's focus question: Why is Mining important to Cornwall?
This week's Maths focus : 2D shape

SESSION 1 ACTIVE

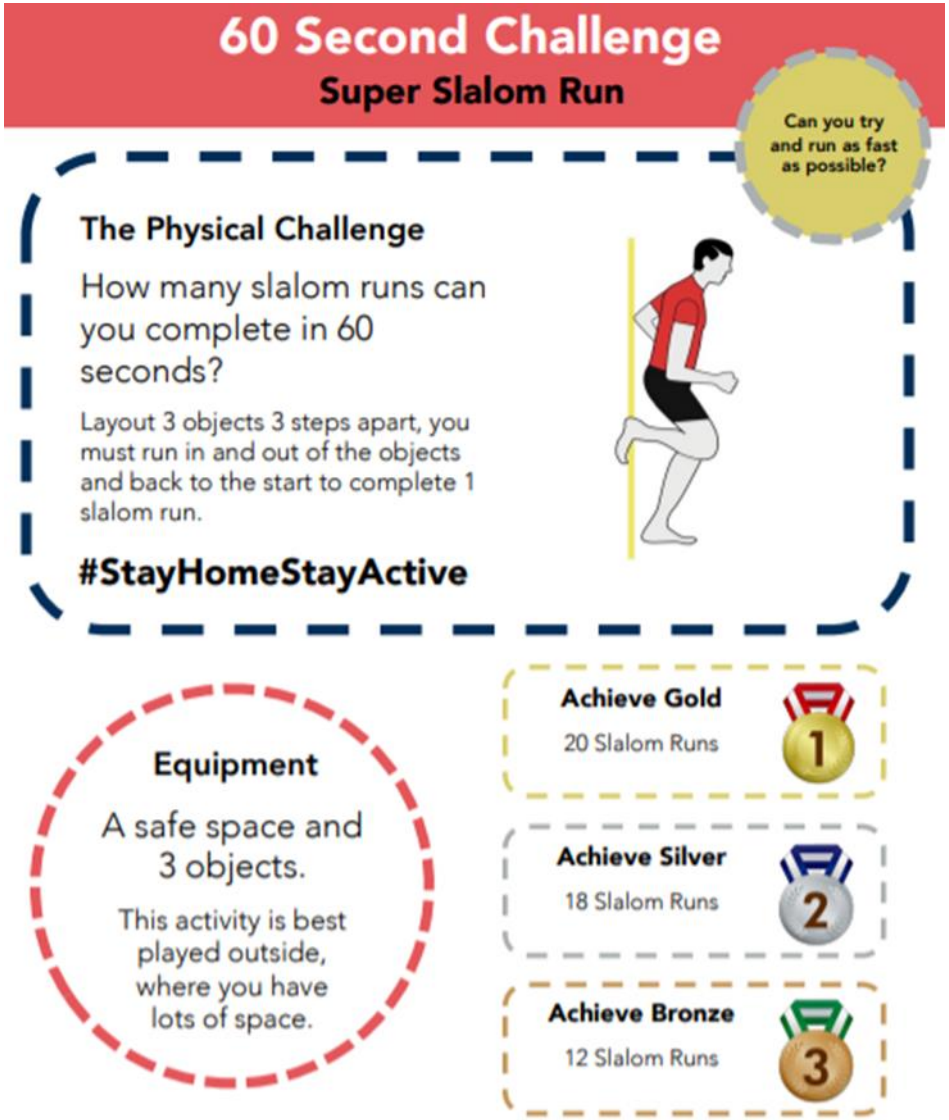

SESSION 2 MATHS

This week's focus question: Why is Mining important to Cornwall?
This week's Maths focus : 2D shape

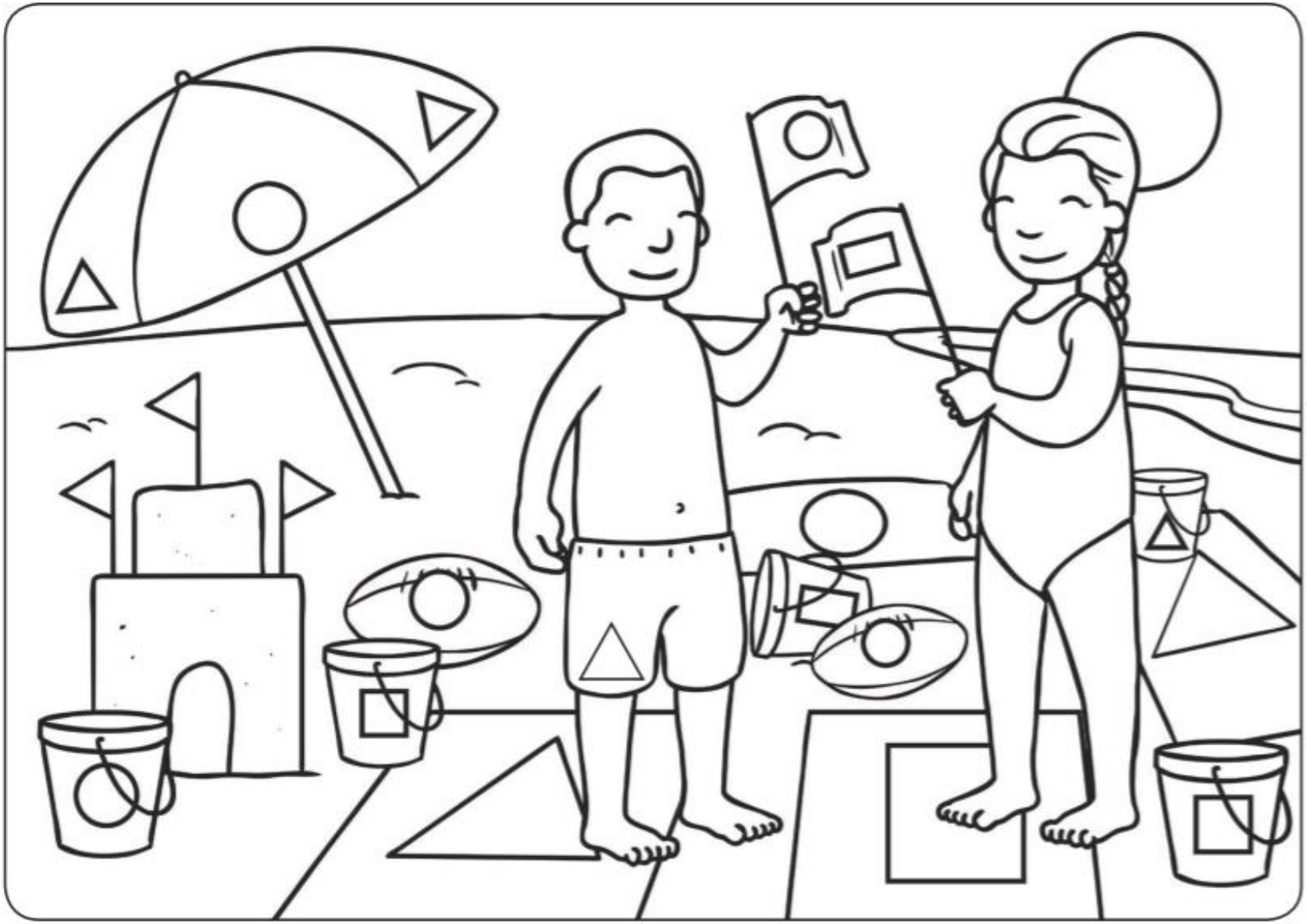

This week's focus question: Why is Mining important to Cornwall?
This week's Maths focus : 2D shape

SESSION 2 ENQUIRY

Cornish Tin Mining

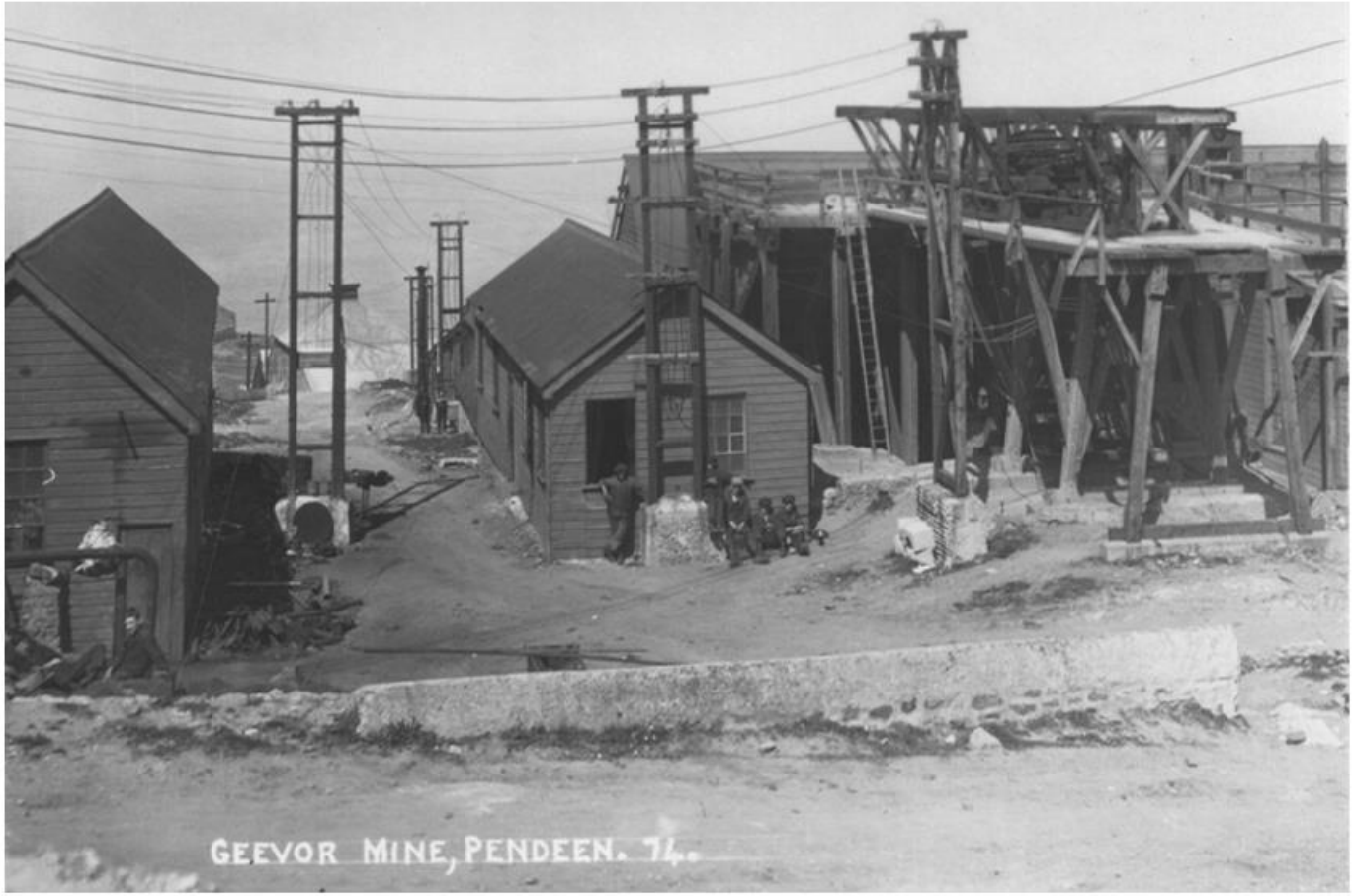

This week's focus question: Why is Mining important to Cornwall?
This week's Maths focus : 2D shape

To extract the tin, the hard rock had to be broken.

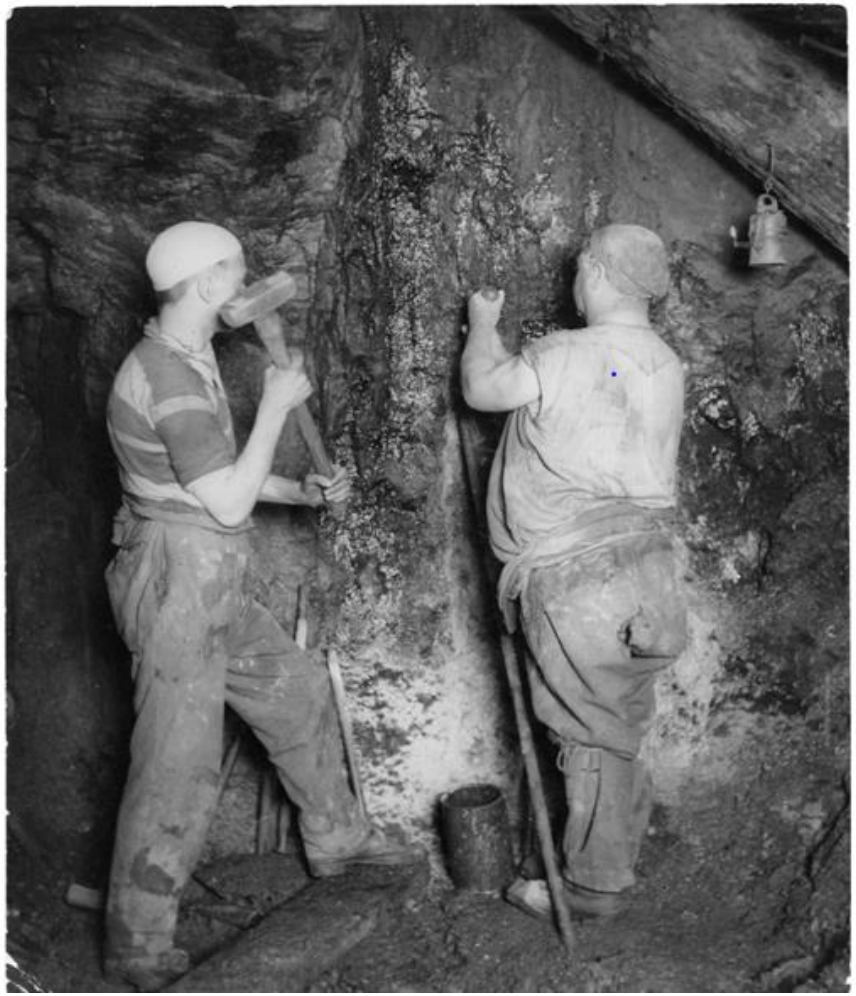

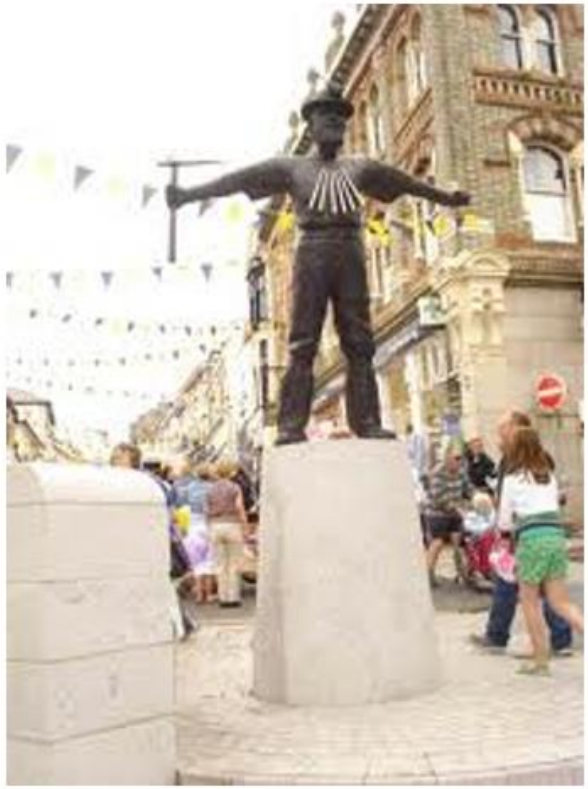

This statue of a tin miner is in Redruth. He is holding a poll pick.

This week's focus question: Why is Mining important to Cornwall?
This week's Maths focus : 2D shape

Blasting with gunpowder enabled more rock to be broken, but it was also dangerous.

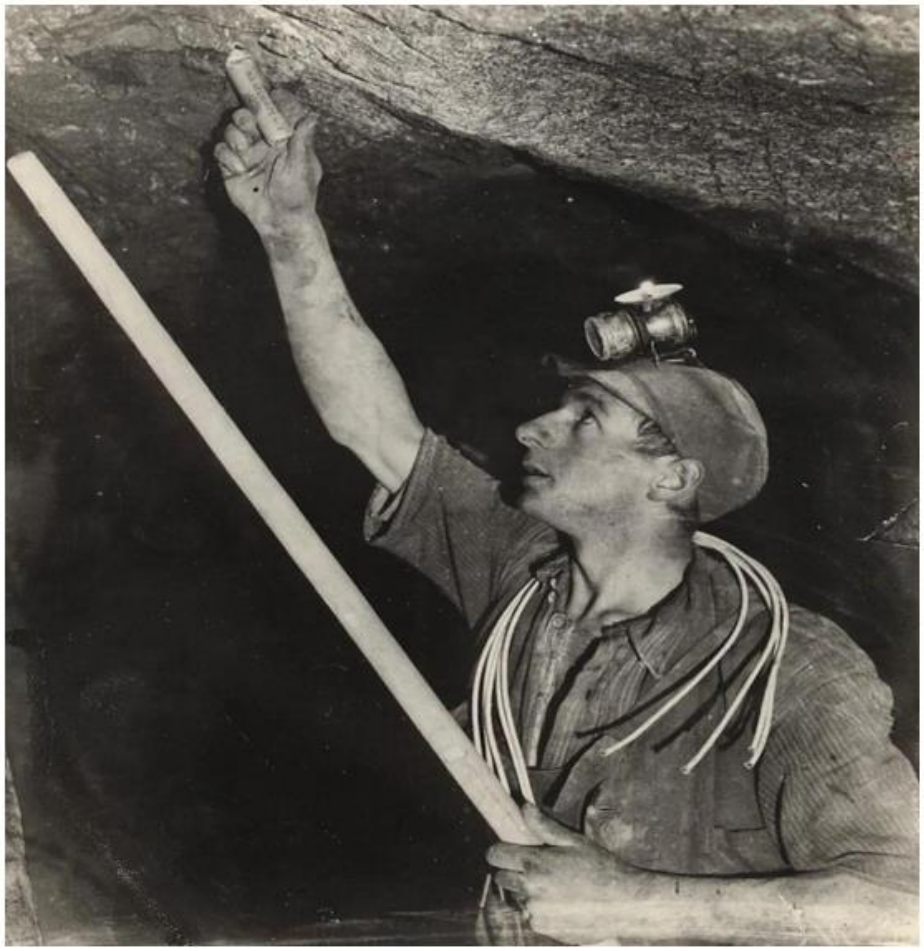

This week's focus question: Why is Mining important to Cornwall?
This week's Maths focus : 2D shape

Hard hats and steel toe capped boots protected the miners.

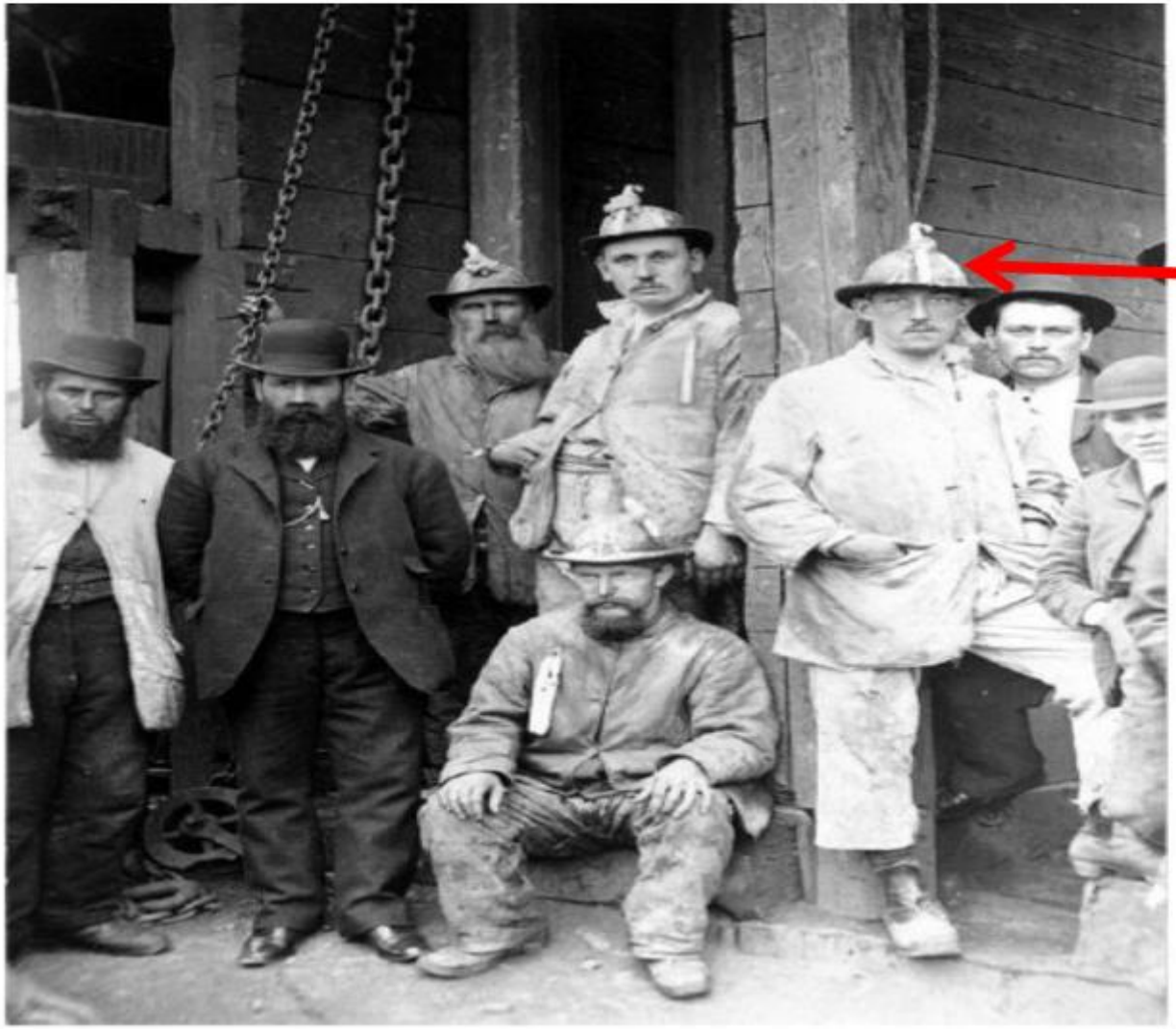

The hats were called **tulls**

This week's focus question: Why is Mining important to Cornwall?
This week's Maths focus : 2D shape

Draw or colour your own tin miner

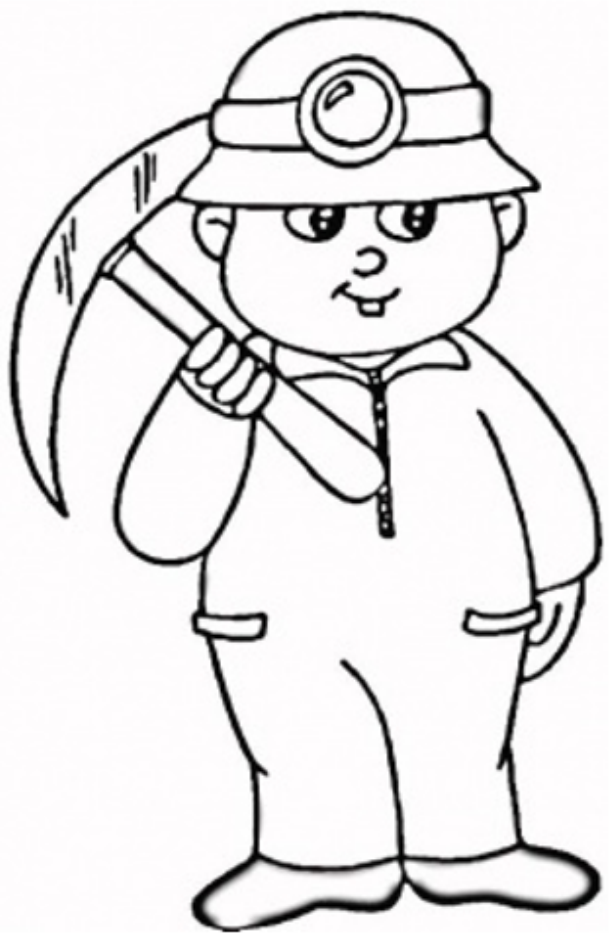

Label your picture using some of these words

tull

poll pick

light

candle

hard hat

hammer

steel toe boots

This week's focus question: Why is Mining important to Cornwall?
This week's Maths focus : 2D shape

A Cornish Tin Miner

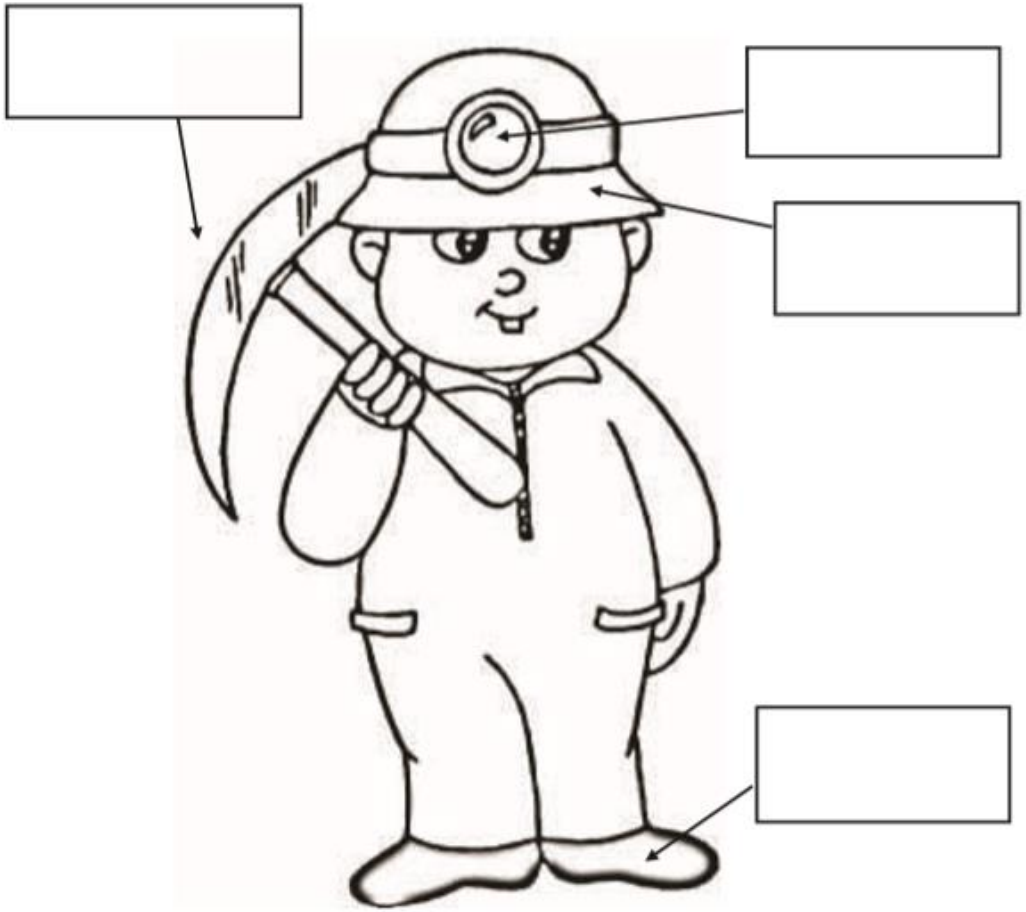

LO: I can label a miner and write at least one sentence about mining.

_____

_____

_____

This week's focus question: Why is Mining important to Cornwall?
This week's Maths focus : 2D shape

SESSION 3 MATHS

Recognise and Name 2D Shapes

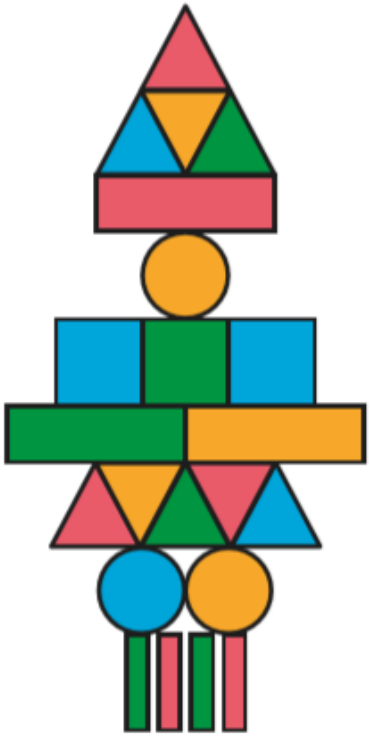

Harjot has built this rocket from 2D shapes. He counted how many of each different shape he used. If he is correct, place a tick. If he is wrong, write the correct number.

triangles	9	
squares	3	
circles	4	
rectangles	6	

Sort 2D Shapes

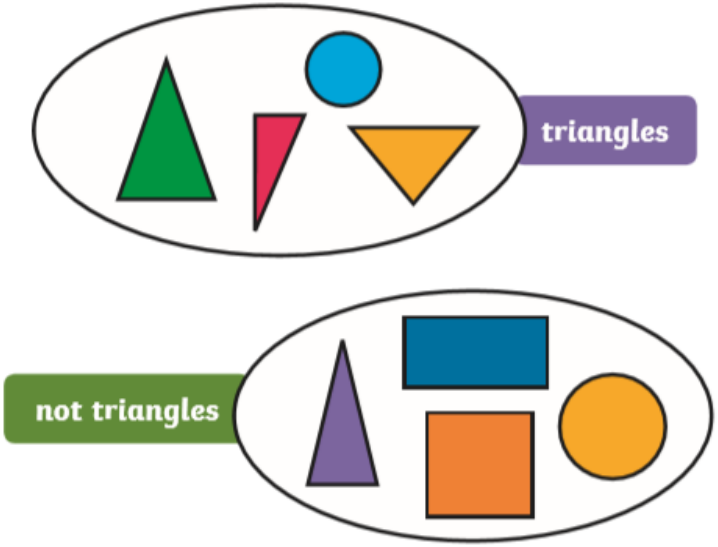

Here are some 2D shapes which Freddy has sorted into 2 groups:

Has he put every shape in the correct group?

Find 2 more shapes which would fit in each hoop.

Can you think of other ways to sort the shapes into 2 or more groups?

USE THE SHAPE WORD MAT BELOW THE HELP YOU WITH THESE TASKS

This week's focus question: Why is Mining important to Cornwall?
This week's Maths focus : 2D shape

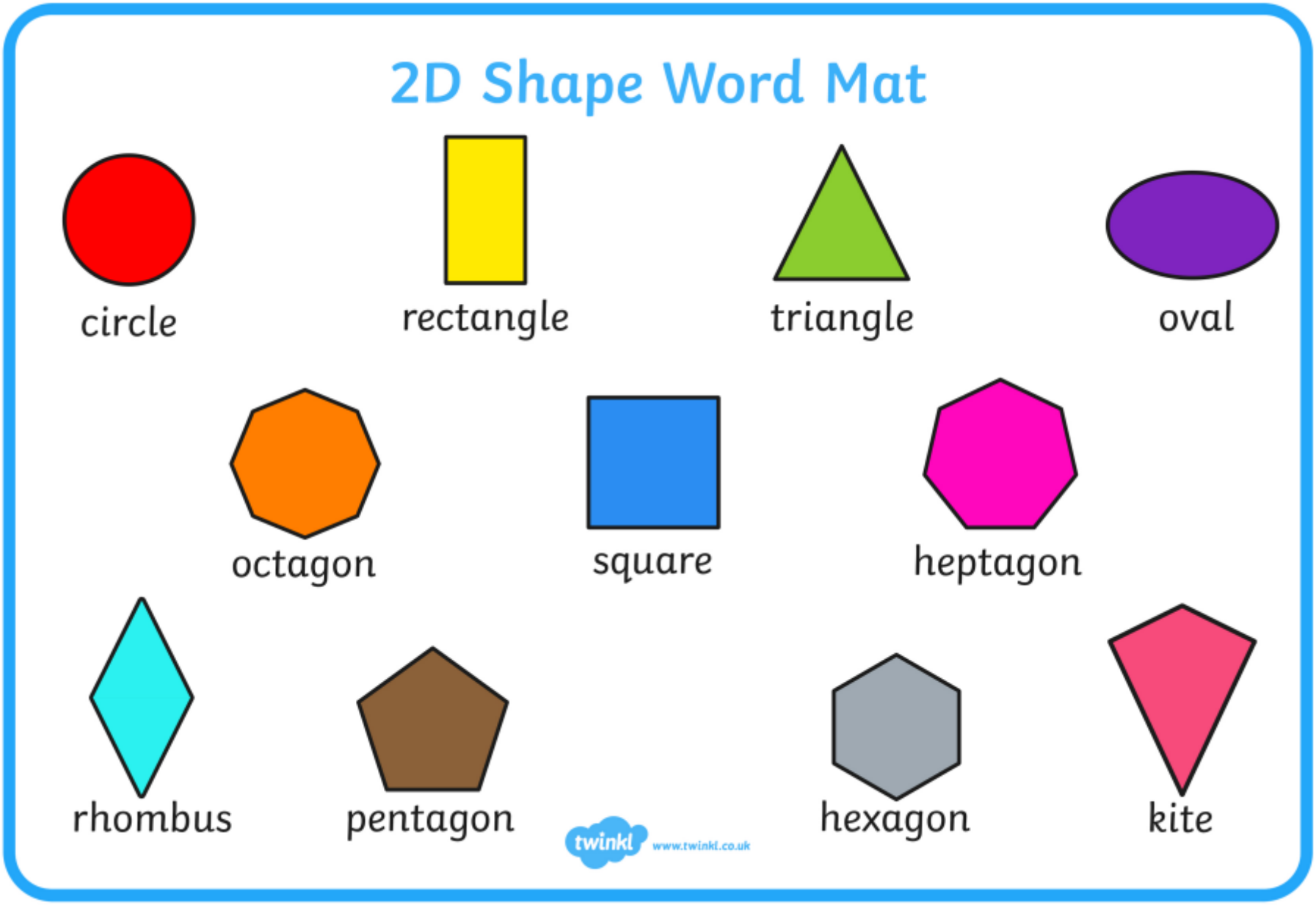

This week's focus question: Why is Mining important to Cornwall?
This week's Maths focus : 2D shape

SESSION 4 TRICKY WORDS

Common Exception Words

a b c d e f g h i j k l m n o p q r s t u v w x y z
A B C D E F G H I J K L M N O P Q R S T U V W X Y Z

the _____	are _____	your _____
a _____	were _____	they _____
do _____	was _____	be _____
to _____	is _____	he _____
today _____	his _____	me _____
of _____	has _____	she _____
said _____	I _____	we _____
says _____	you _____	no _____